2023 Day 8

#PuzzleAdventCalendar

Created by David Millar (;)
(dave@davegoesthedistance.com)
https://thegriddle.net · @thegriddle@puz.fun

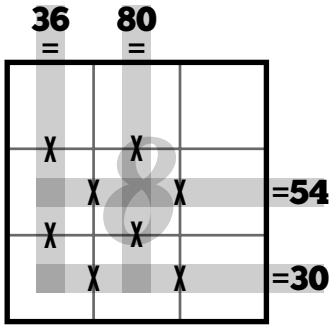

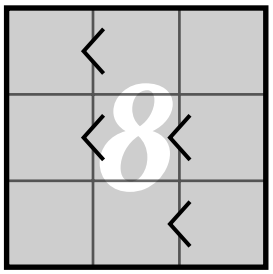

Place the numbers 1 through 9 into the 3x3 block while making sure that the multiplication problems are correct.

The triangle braces must point toward the smaller of the two neighboring digits.

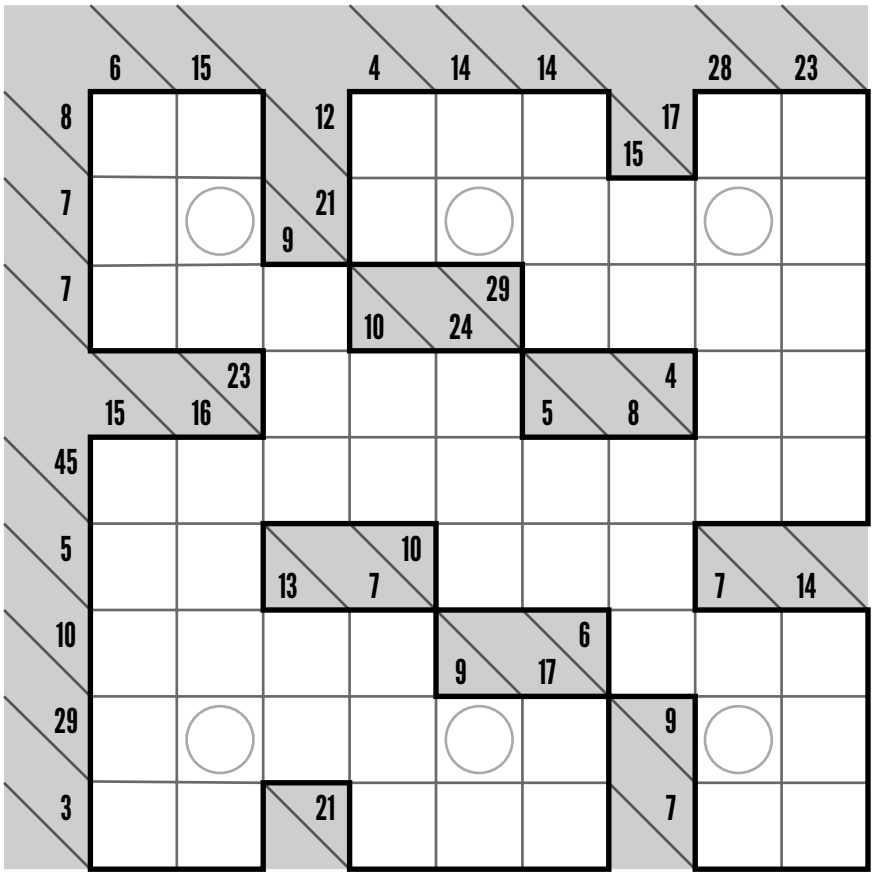

Today's feature puzzle is Kakuro. Place digits from 1 to 9 into each grid cell to form the sums provided. No row or column segment may repeat a digit.